WORKSHEETS (LEMBAR KERJA)

Mata Kuliah	**:**	**Anatomi**
Materi	**:**	**Musculoskeletal**
NIM/Nama Mahasiswa	**:**	

No	Keterangan		Pembahasan
1	Jumlah tulang manusia ……. Tulang Terdiri atas :……..		
2	Jelaskan klasifikasi Tulang menurut bentuknya		
3	Sistem skeletal		
4	Jelaskan fungsi sendi dan contohnya		
5	Cranium		

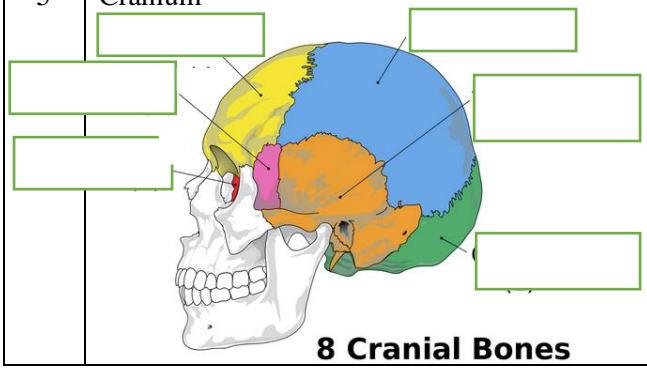

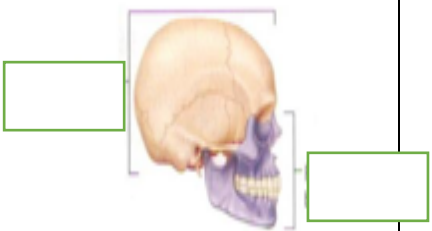

Axial sceleton	Apendicular sceleton

No	Keterangan		Pembahasan
	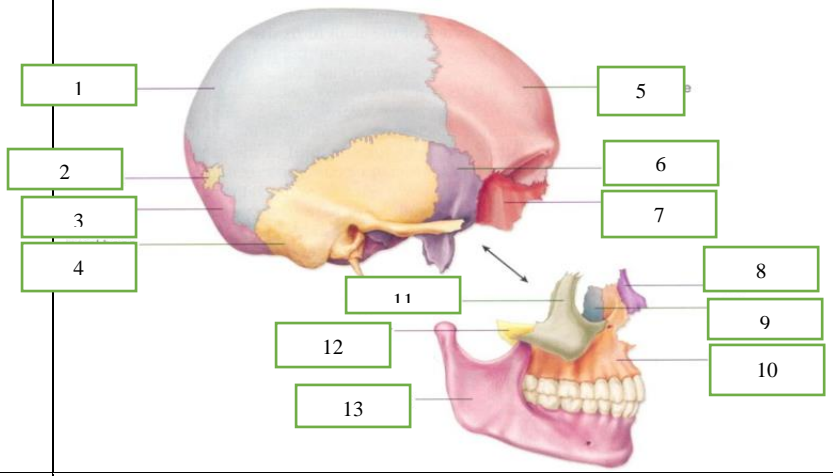		
	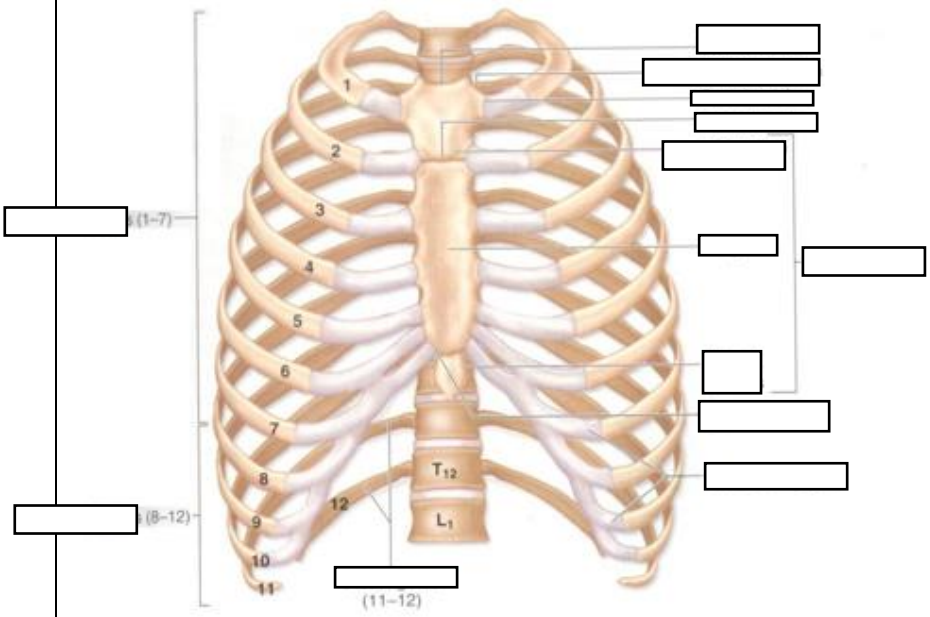		
	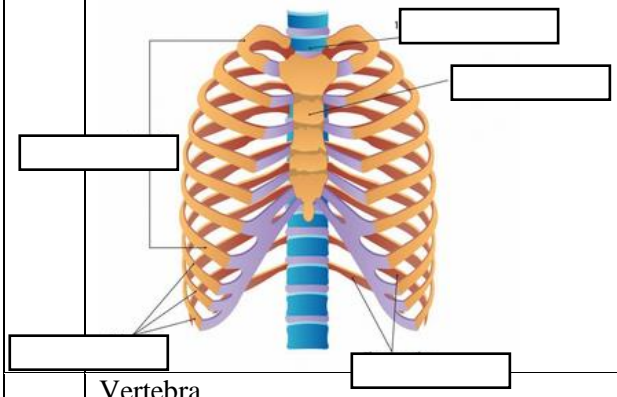 Vertebra		

No	Keterangan		Pembahasan
	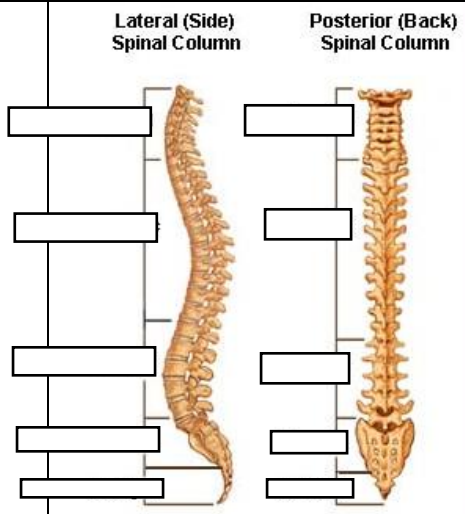		
	Sacrum 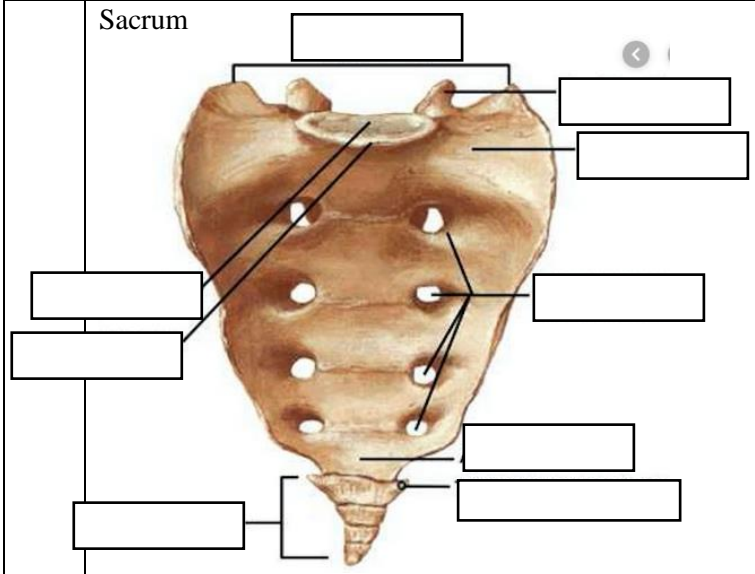 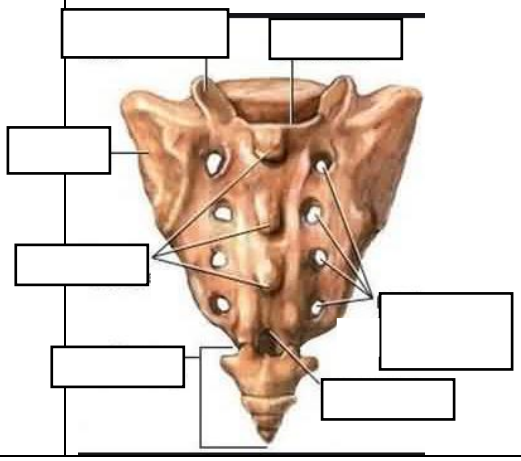		

No	Keterangan		Pembahasan
	Pectoral/shoulder girdle 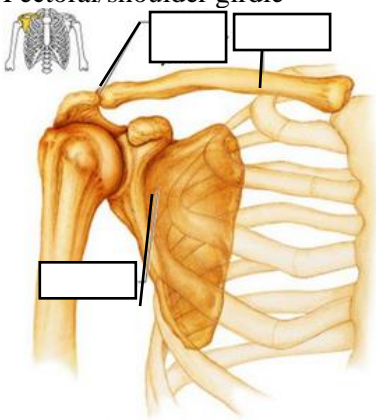		
	Upper limb bones 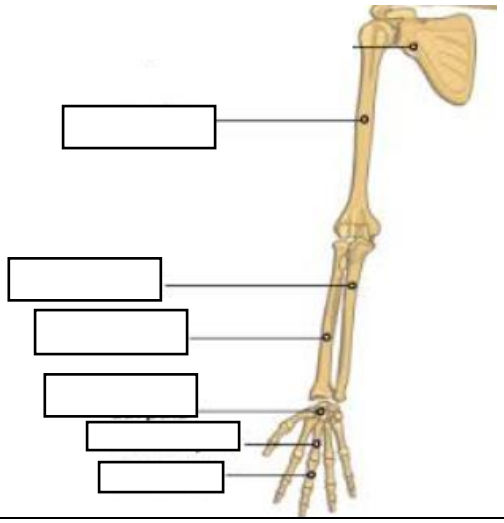		
	Hip/pelvis 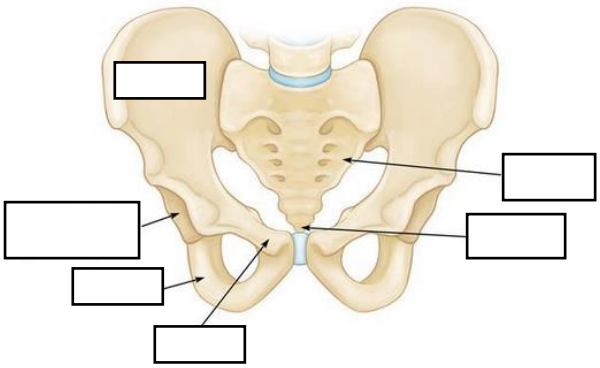		Os coxae terdiri dari …..……, ……., dan ……

No	Keterangan		Pembahasan
	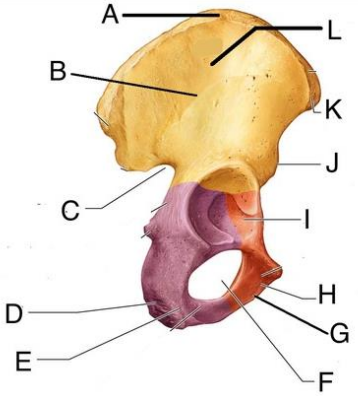 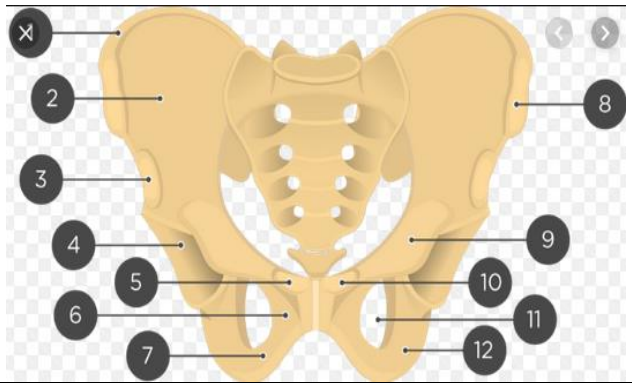		
	Lower limb bones 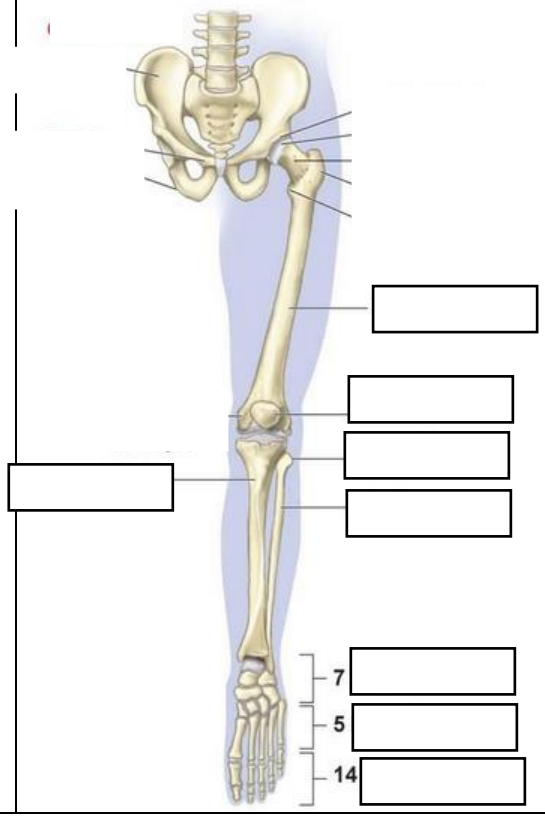		